Math Made Easy!

Parents' Workshop
Primary 1 and 2

31st January 2015

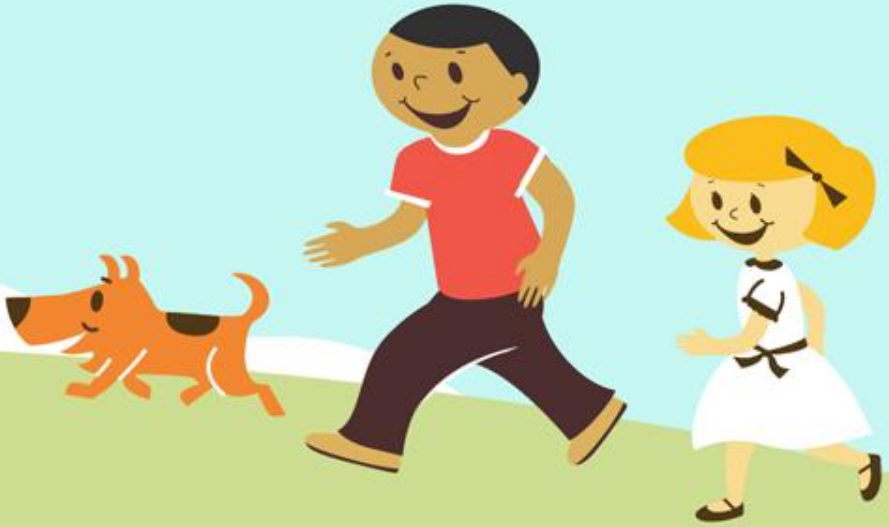

Some useful reminders…

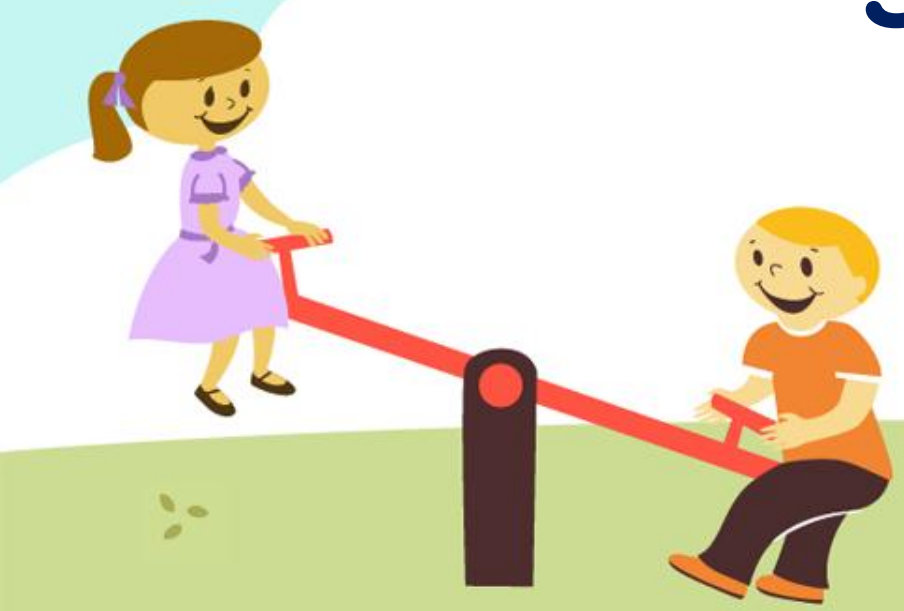

Example 1

Amy has 10 stickers. Lisa has 7 more stickers than Amy. How many stickers do the two children have altogether?

Label each step of the working.

Lisa → 10 + 7
= 17

altogether → 17 + 10
= 27

Write statement

They have 27 stickers altogether.

draw a line for side working.

write unit (stickers) in the answer blank.

Answer: 27 stickers

Model Drawing

Part-whole Model

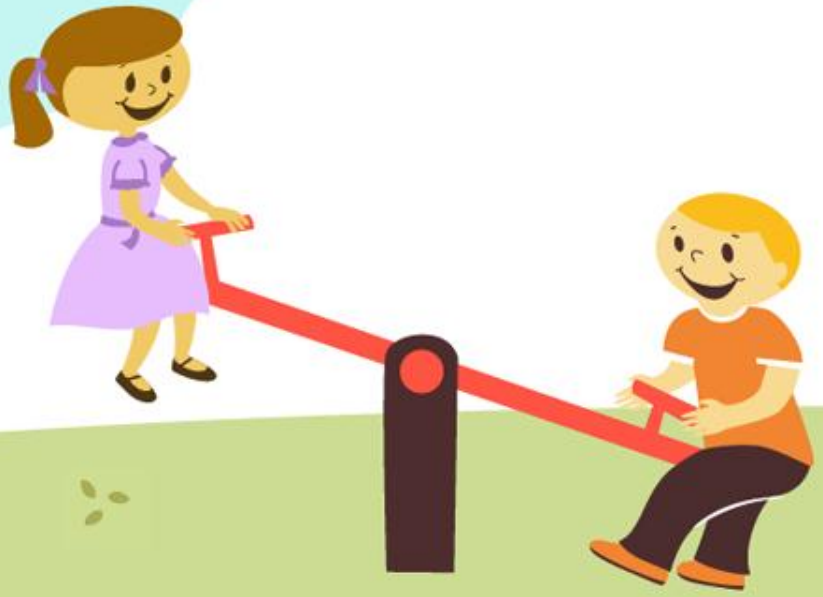

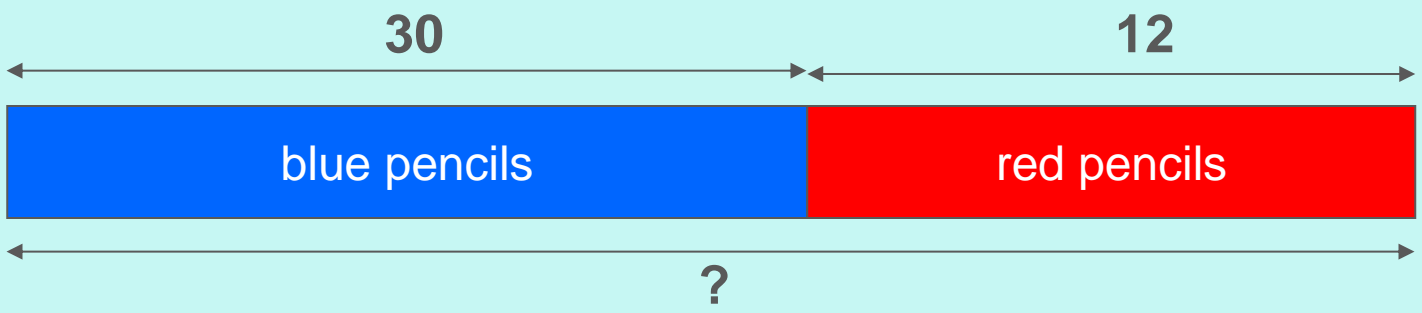

Tom has 30 blue pencils and 12 red pencils.

How many pencils has he altogether?

30 + 12 = 42

He has 42 pencils altogether.

Checking for Accuracy!

42 – 30 = 12
or
42 – 12 = 30

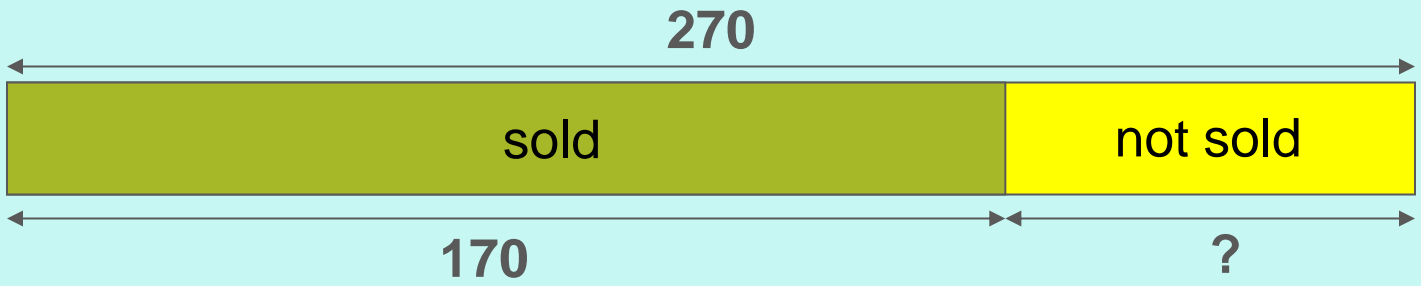

Mrs Chan baked 270 cookies.

She sold 170 cookies.

How many cookies were not sold?

270 - 170 = 100

100 cookies were not sold.

Checking for Accuracy!

170 + 100 = 270

Let's try!

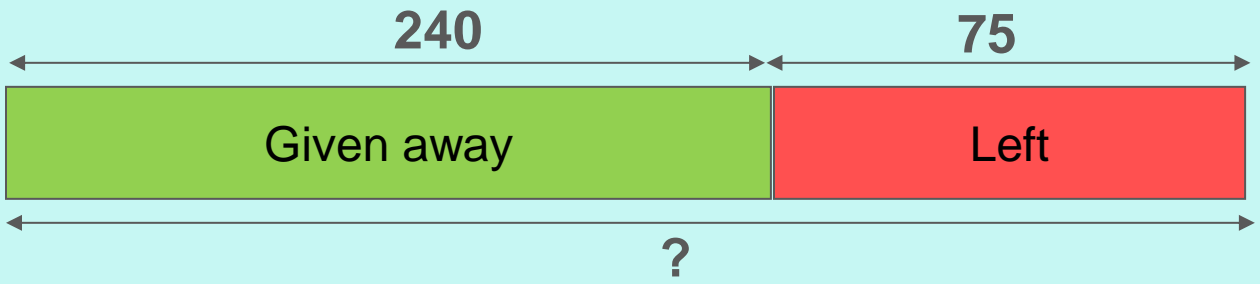

After giving away 240 balloons,

Rahman had 75 balloons left.

How many balloons did Rahman have at first?

240 + 75 = 315

There were 315 balloons at first.

Checking for Accuracy!

315 – 75 = 240
Or
315 – 240 = 75

Model Drawing

Comparison Model

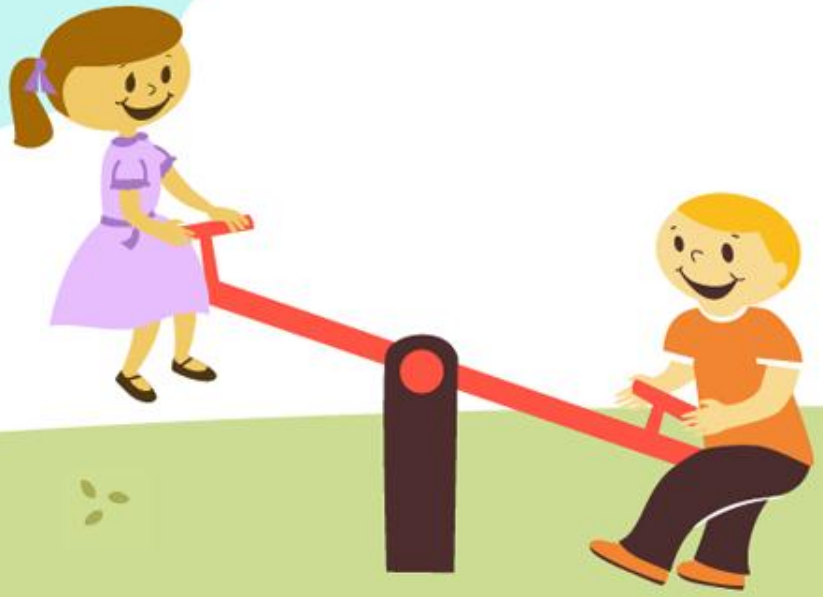

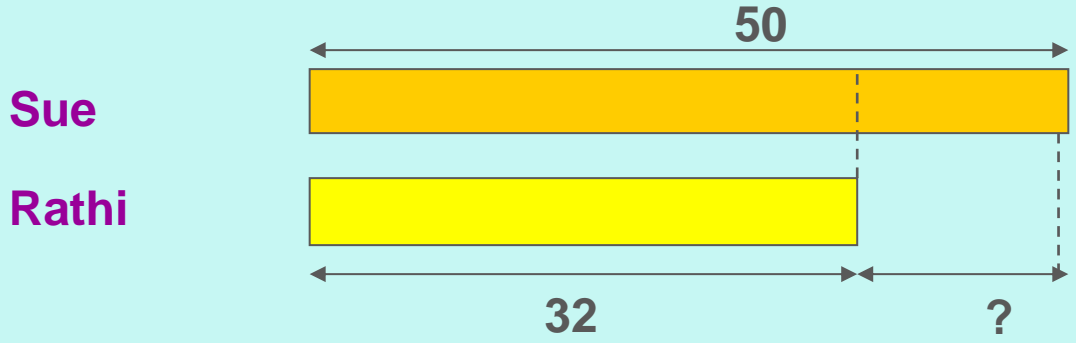

Sue has 50 books.

Rathi has 32 books.

How many more books has Sue than Rathi?

50 – 32 = 18

Sue has 18 more books than Rathi.

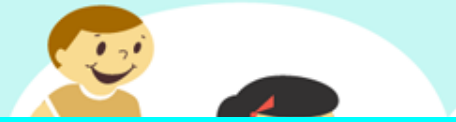

Checking for Accuracy!

18 + 32 = 50

Note:

Notice that Sue has more books than Rathi. The question mark shows the difference in numbers of paper clips between the two girls.

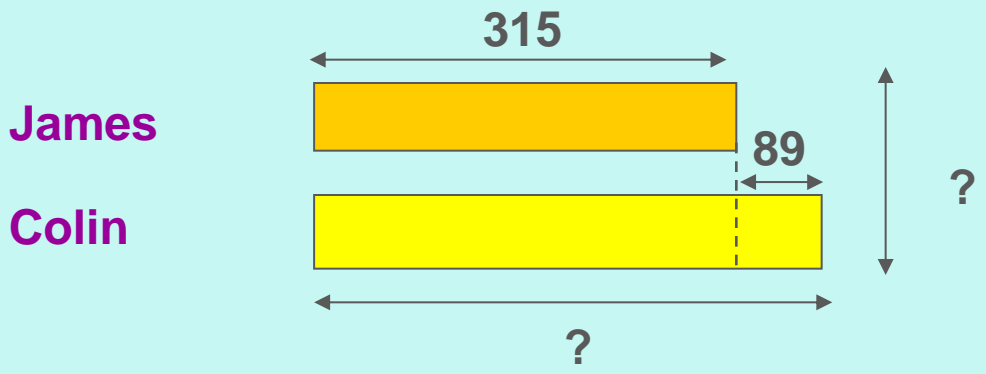

James has 315 stamps.

Colin has 89 more stamps than James.

How many stamps do they have in all?

James has fewer

Colin has more

Colin → 315+ 89 = 404

Altogether → 315 + 404 = 719

They had 719 stamps in all.

Checking for Accuracy!

719 – 315 = 404

404 – 89 = 315

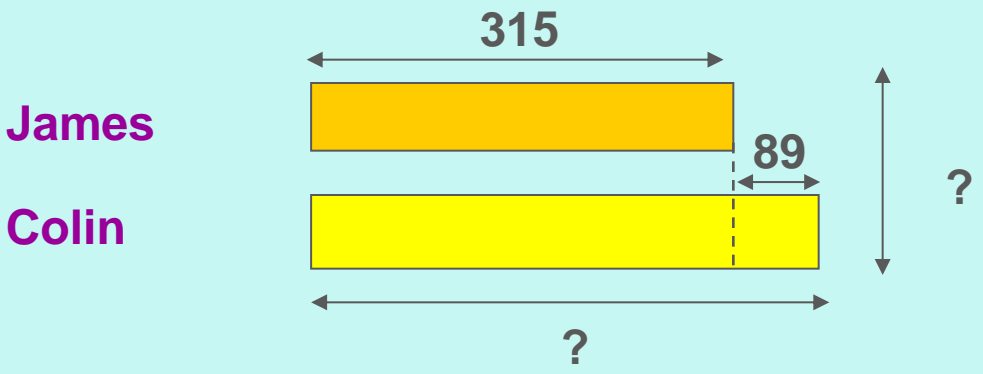

James has 315 stamps.

He has 89 fewer stamps than Colin.

How many stamps do they have in all?

Colin → 315 + 89 = 404

Altogether → 315 + 404 = 719

They had 719 stamps in all.

James has fewer

Colin has more

Checking for Accuracy!

719 – 315 = 404

404 – 89 = 315

Let's try!

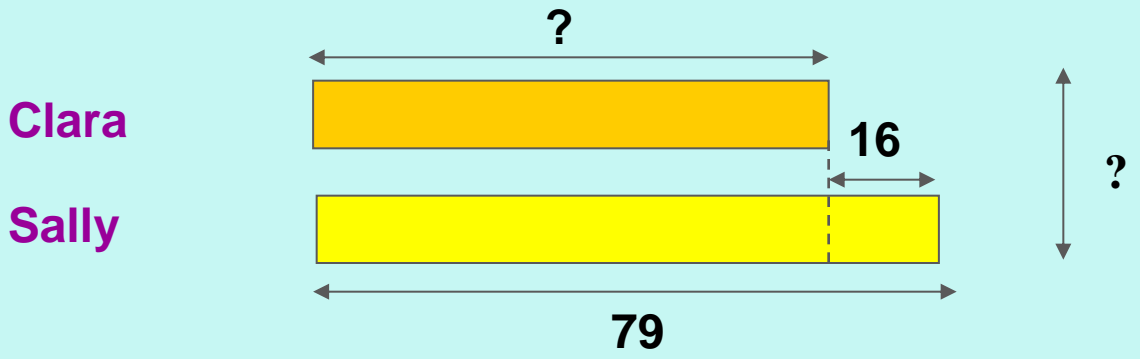

Sally has 79 hair clips.

She has 16 more hair clips than Clara.

How many hair clips do they have altogether?

Workings:

Clara → 79 - 16 = 63

Altogether → 79 + 63 = 142

Checking for Accuracy!

142 - 79 = 63

63 + 16 = 79

They have 142 hair clips altogether.

Common Mistakes

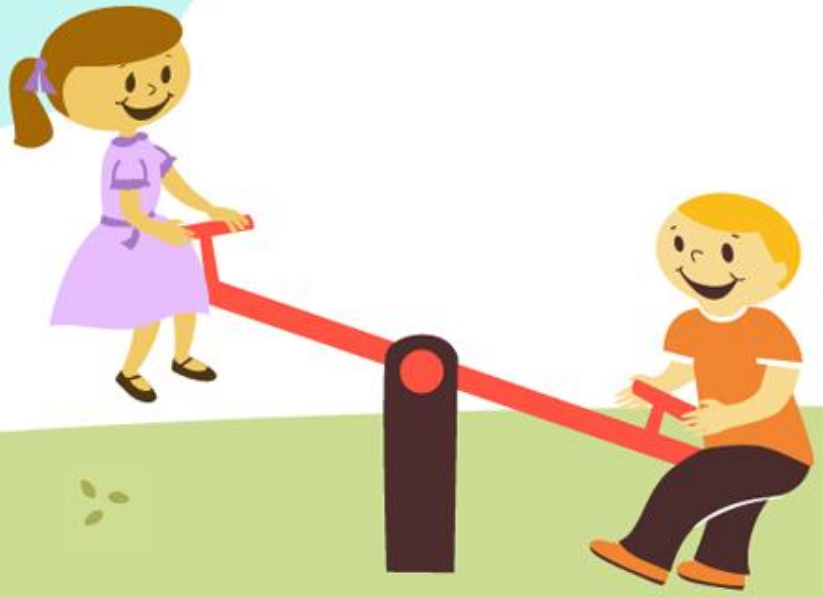

No Labelling /Wrong Label

Do these word problems.
Draw models to help you.

(7)

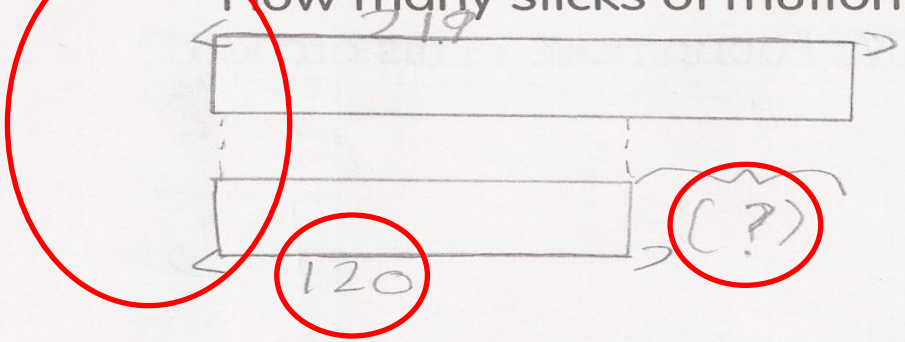

At a barbeque party, Flora ordered 219 sticks of chicken *satay*. She ordered 120 more sticks of chicken *satay* than mutton *satay*. How many sticks of mutton *satay* did Flora order?

219
−120
99

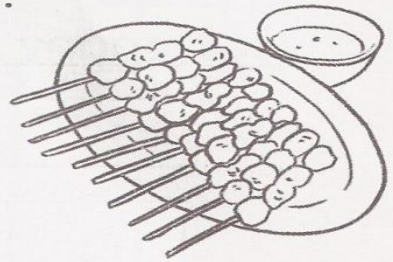

219 − 120 = 99

Flora ordered 99 sticks of mutton *satay*.

Wrong Model

(5)

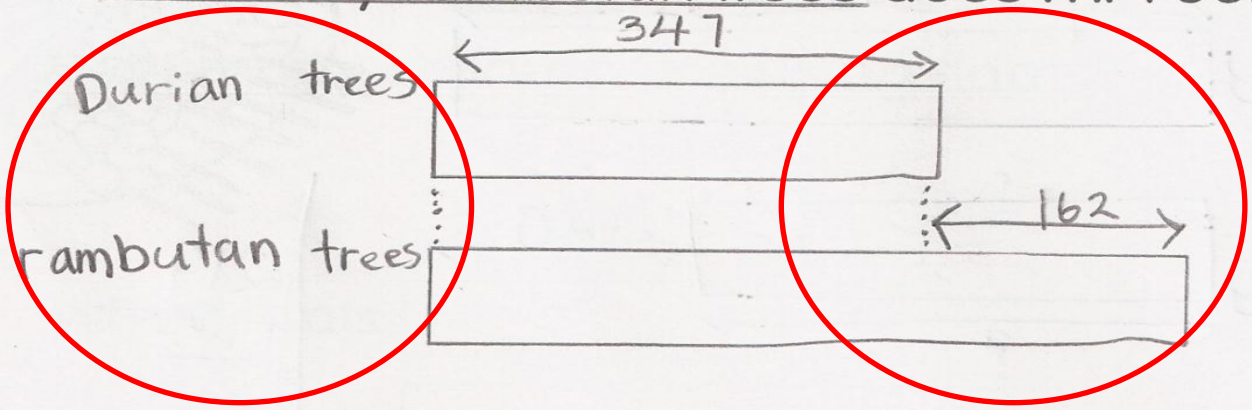

Mr Foong has 347 durian trees in his orchard.
He has 162 more durian trees than rambutan trees in his orchard.
How many rambutan trees does Mr Foong have in his orchard?

$$\begin{array}{r} 347 \\ +\,162 \\ \hline 509 \end{array}$$

Mr Foong has 509 rambutan trees in his orchard.

Look for Patterns

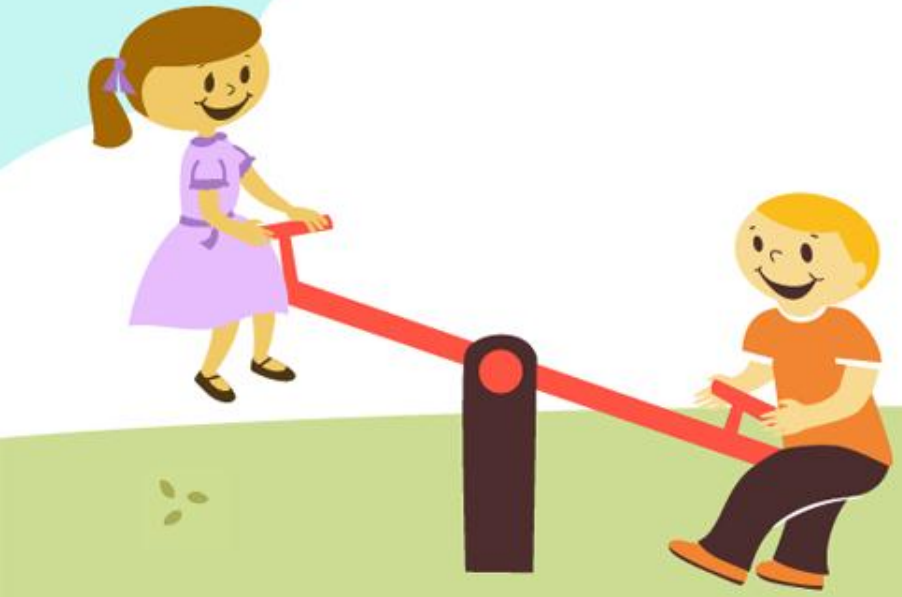

Number Patterns

- Find the missing number in a series/group of numbers.
- Involves the four operations (+, -, ×, ÷).

Primary 1	• Addition & subtraction
Primary 2	• Addition & subtraction • Multiplication & division

Addition & Subtraction

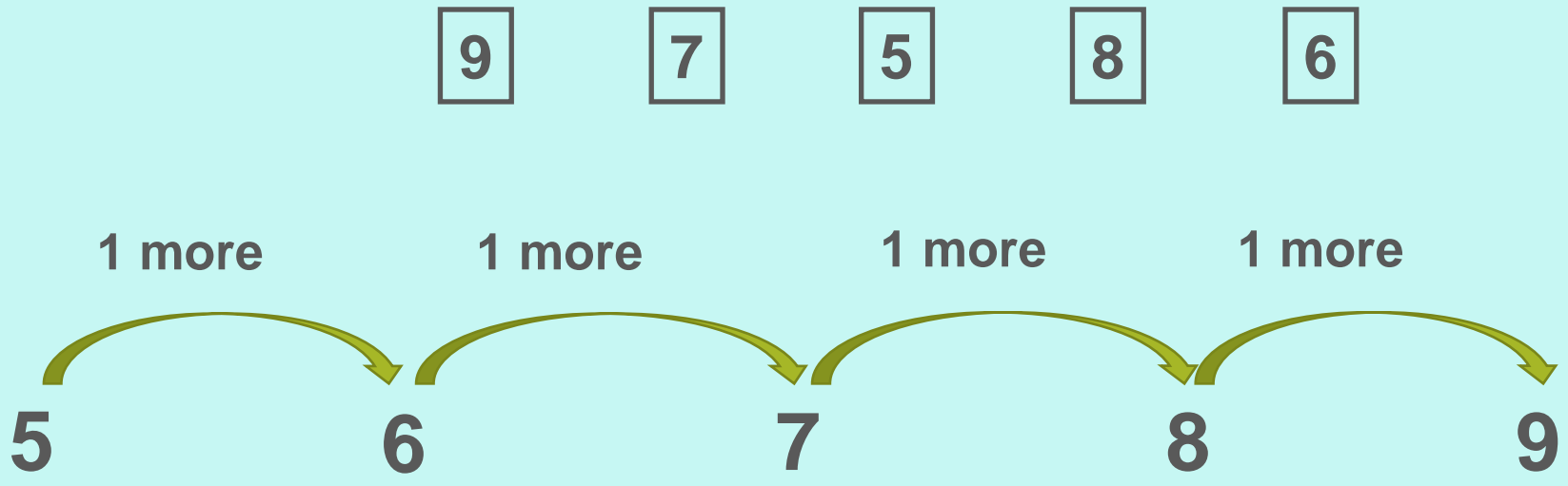

We can make a number pattern using all these numbers.

What is the rule of the pattern?

Each number is 1 more than the number before it.

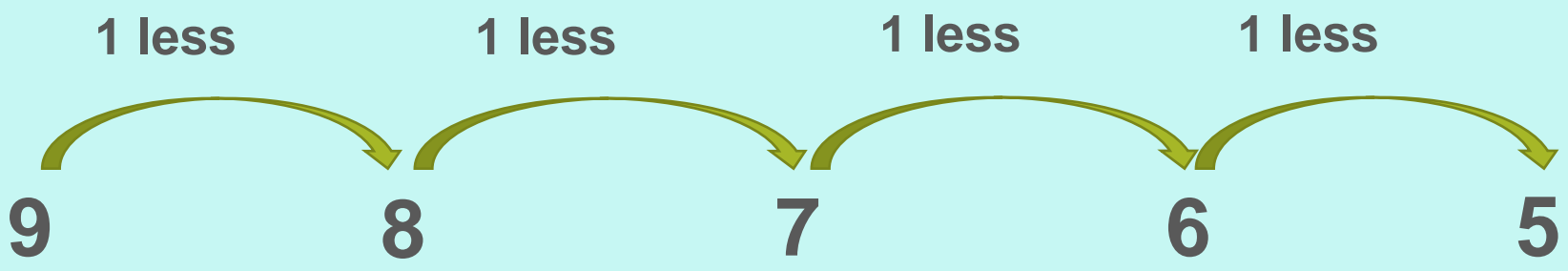

We can also make a pattern this way.

What is the rule of the pattern?

Each number is 1 less than the number before it.

Addition & Subtraction

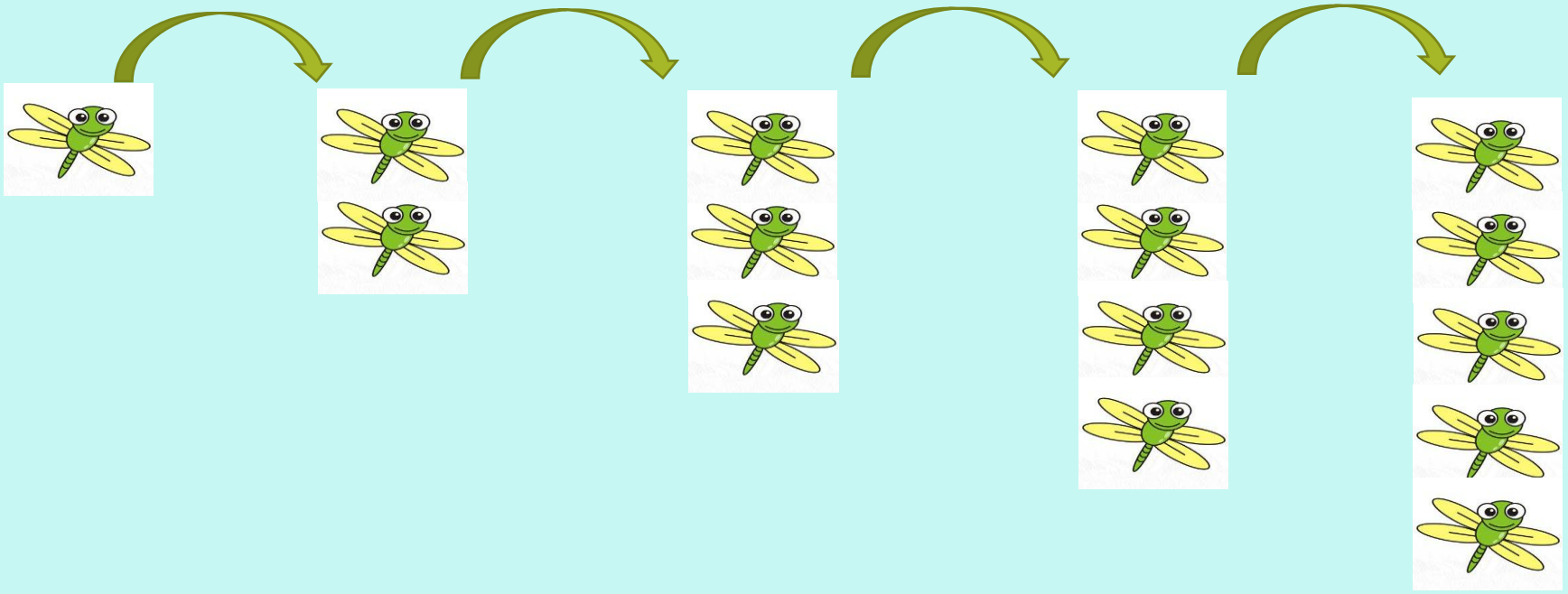

We can make number patterns using 1 more.

1 more 1 more 1 more 1 more

1 2 3 4 5

Addition & Subtraction_

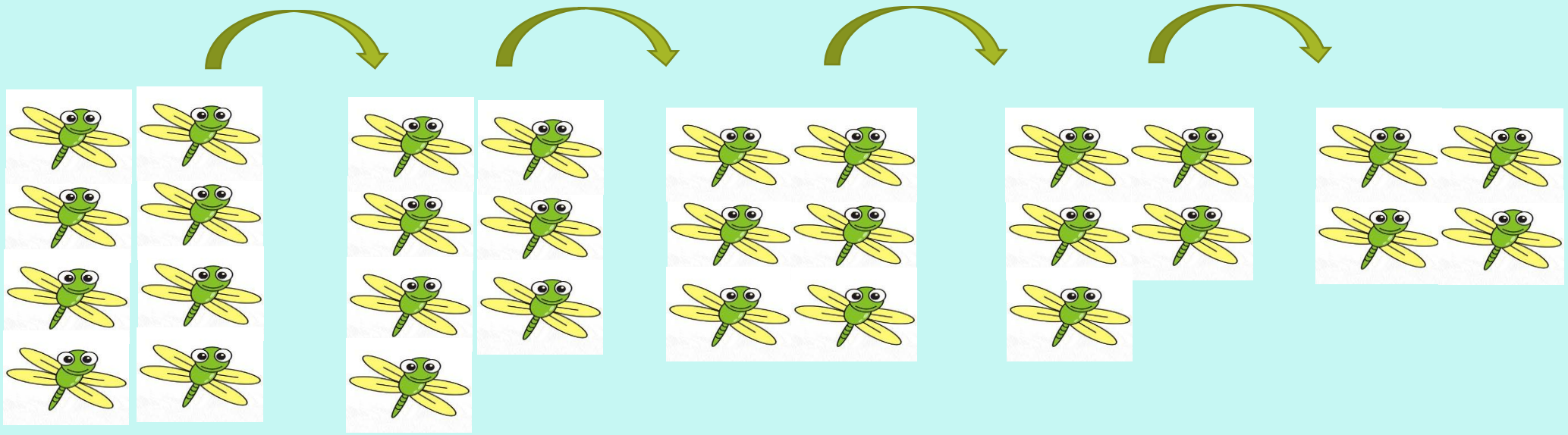

We can make number patterns using 1 less.

1 less 1 less 1 less 1 less

8 7 6 5 4

Addition & Subtraction

What is the rule of the pattern?

20 → 21 → 23 → 26 → **30**

+ 1 + 2 + 3 + 4

39 → **36** → 33 → 30 → 27

- 3 - 3 - 3 - 3

Multiplication & Division

Examples

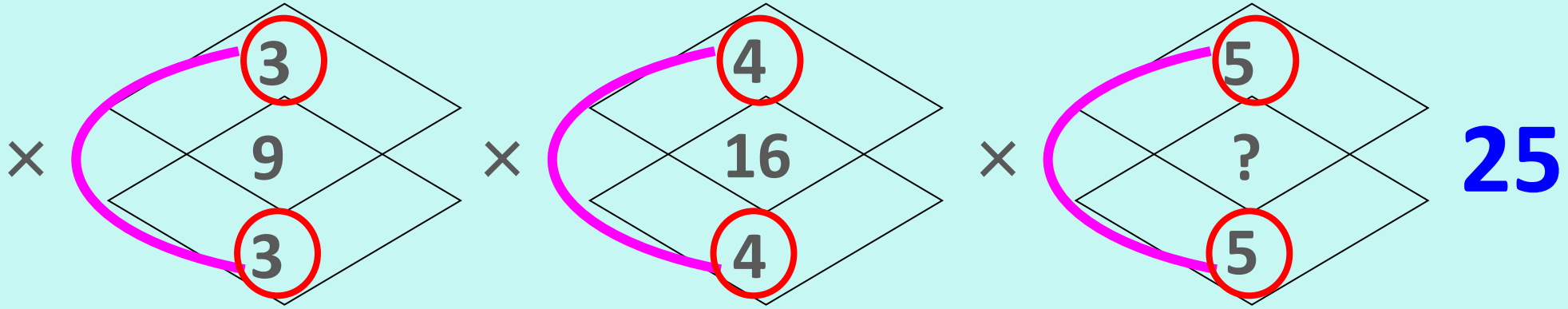

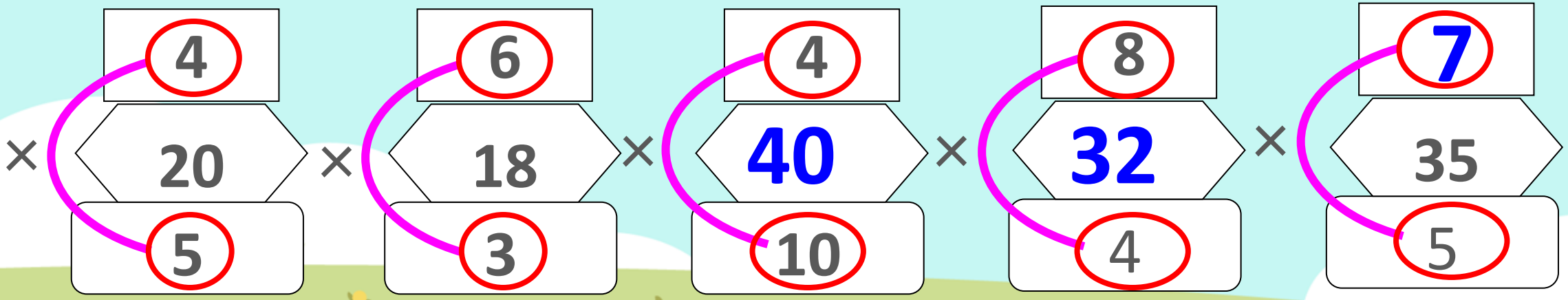

What is the rule of the pattern?

Let's try!

1.

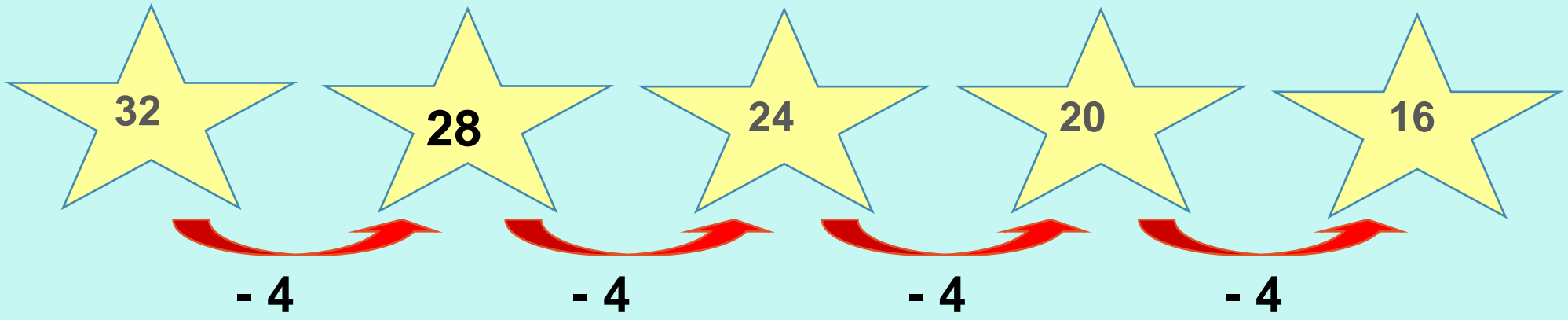

Find the pattern and fill in the missing number:-

2.

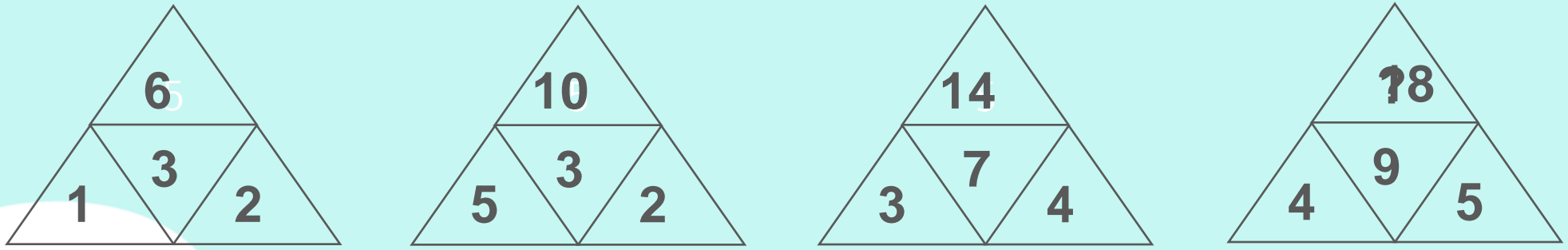

1+3+2 5+3+2 3+7+4 4+9+5

The missing number is ___18___.

Look for Patterns - Shapes

Let's Learn

These shapes have different shapes and colours.

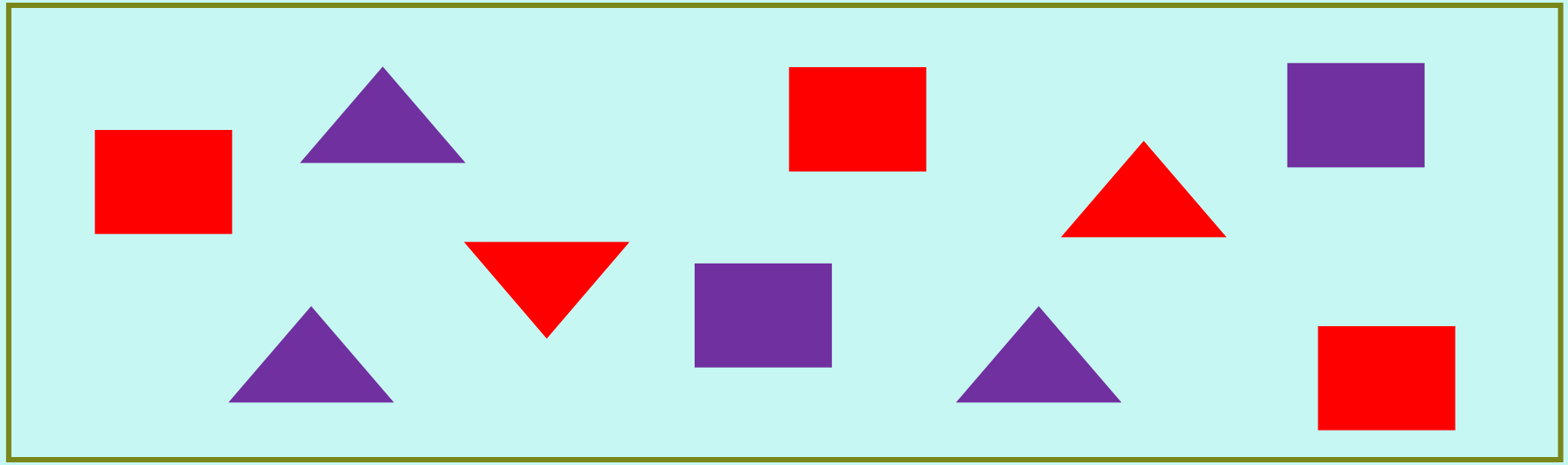

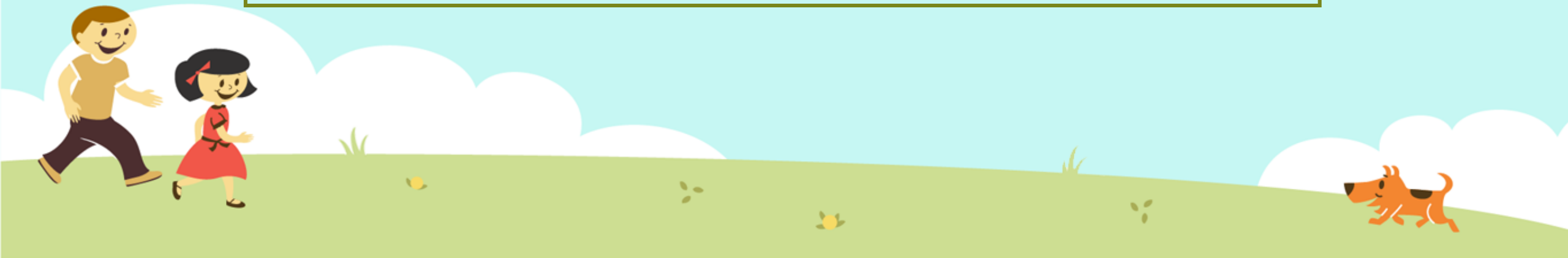

Shapes can be grouped according to shapes.

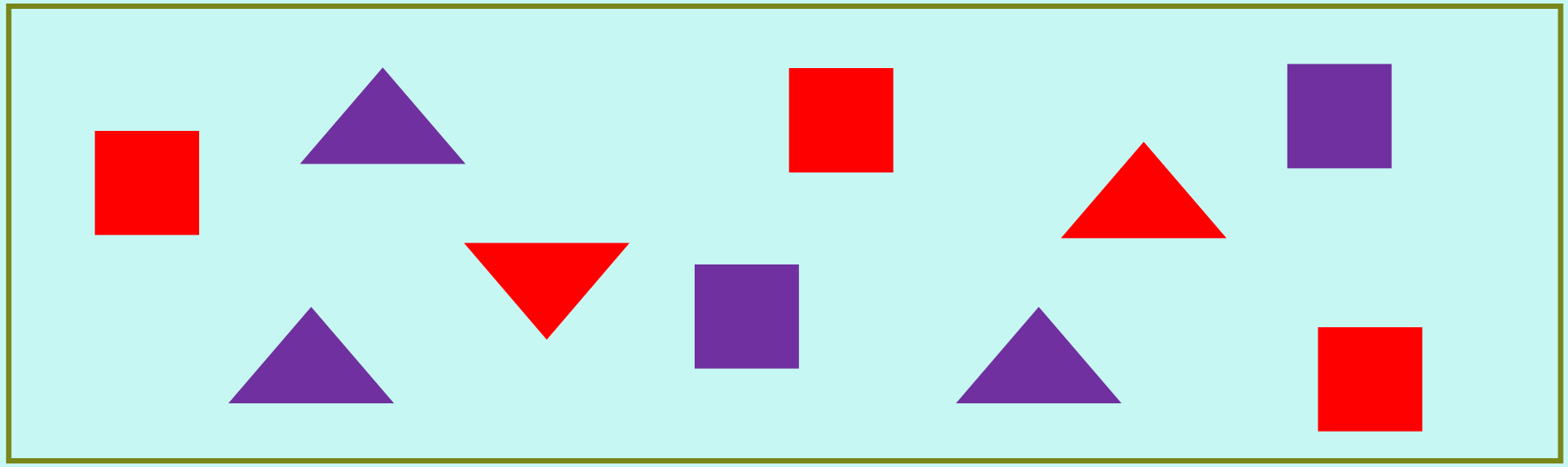

Triangle

Square

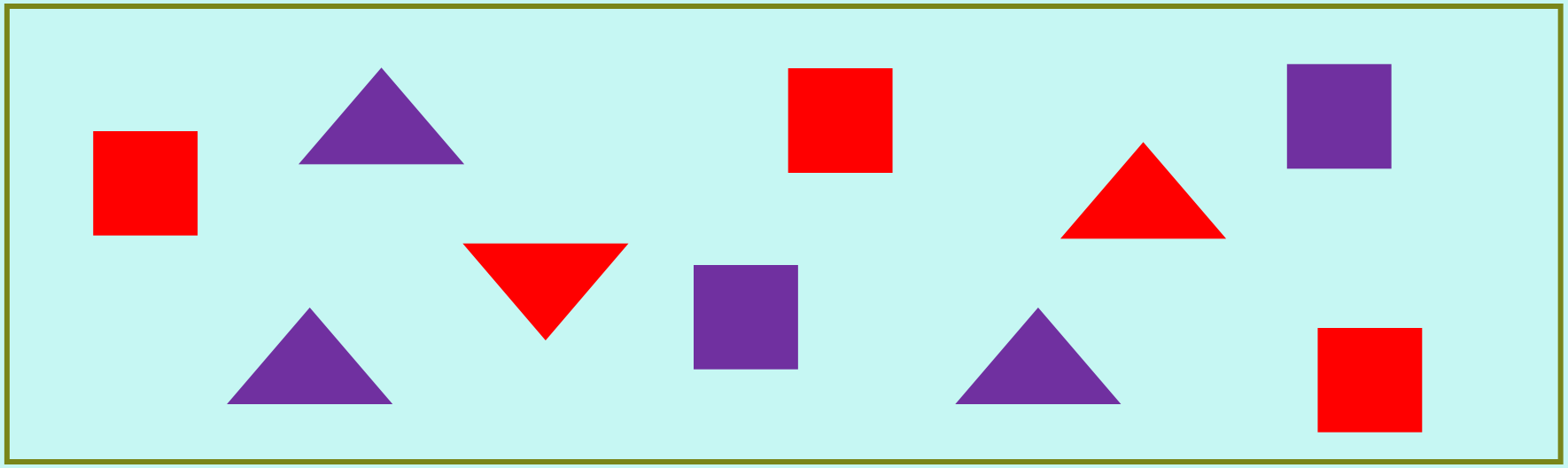

Shapes can be grouped according to colour.

Purple	Red

Shapes can be grouped according to size.

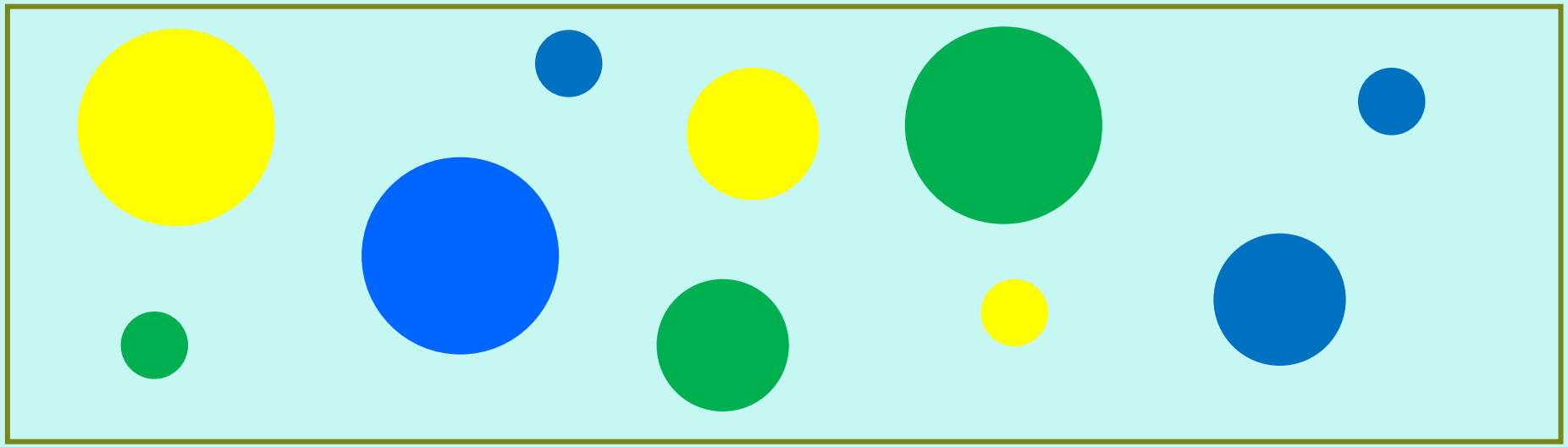

Large	Medium	Small

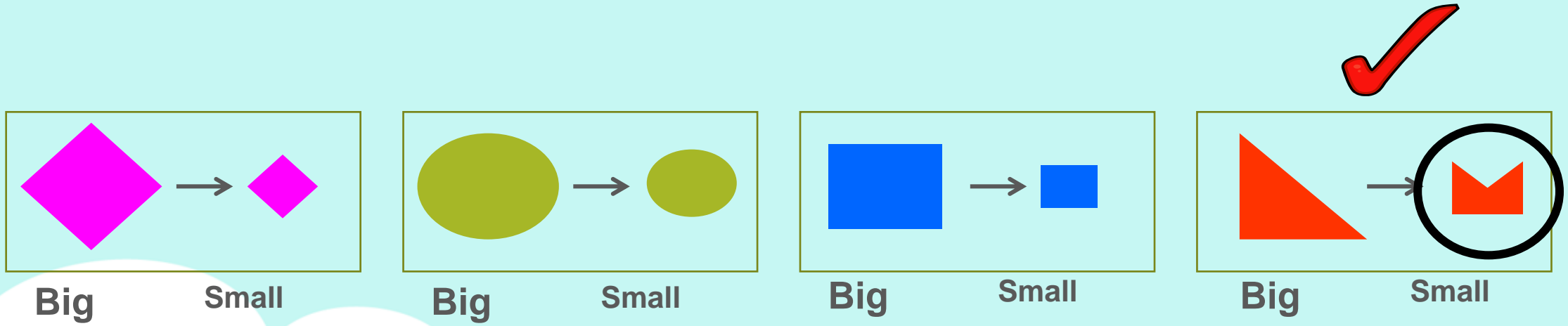

What is the rule of the pattern?

Size

and

orientation

Look for Patterns: Let's Learn

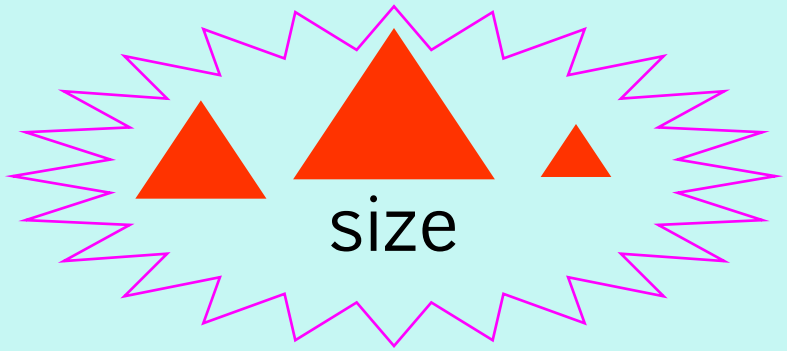

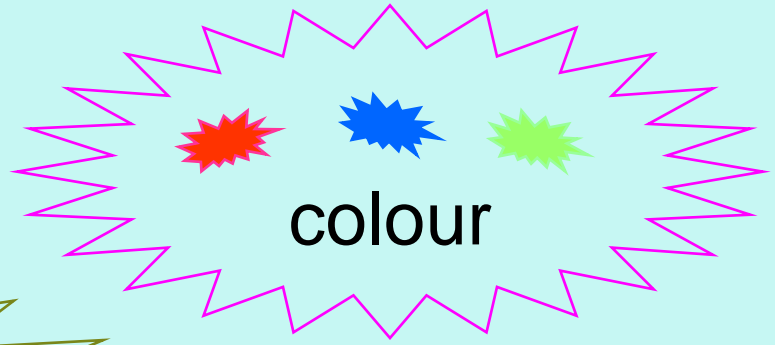

Patterns can be formed by a change in…

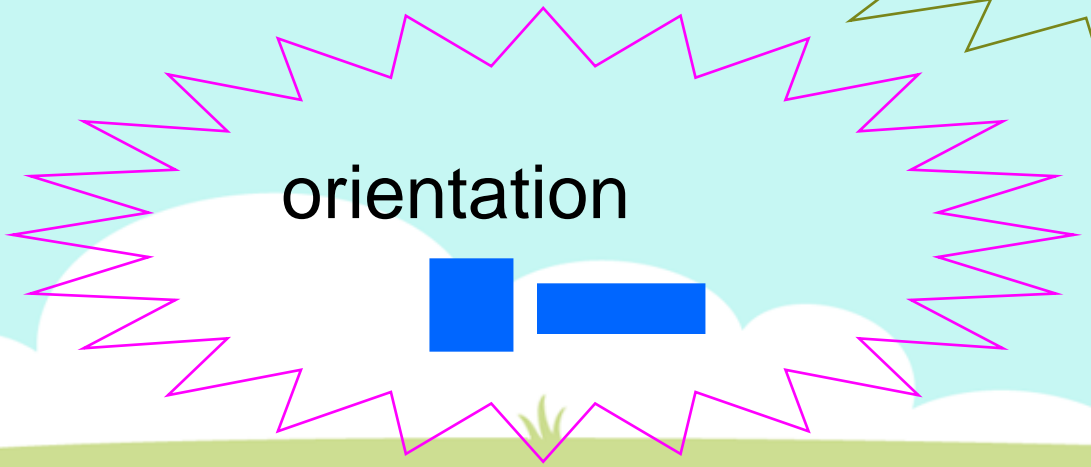

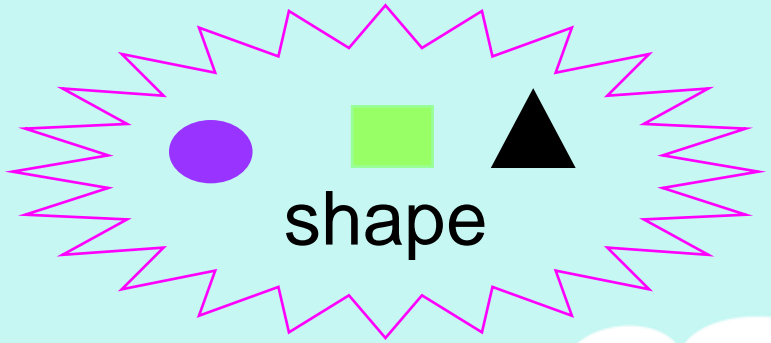

Look for Patterns: Let's Try

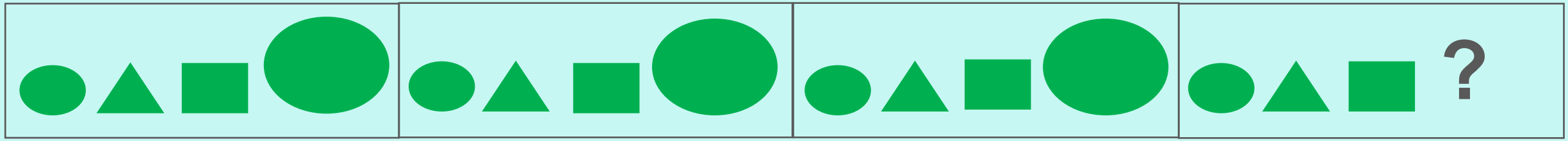

Study the shapes.

Look for the pattern that repeats.

? must be 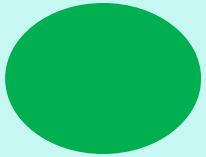

Let's Try!

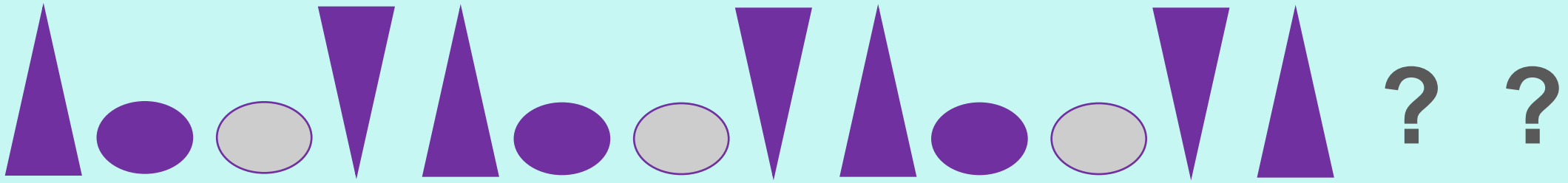

Look for the pattern.
What shapes come next?

? ? must be 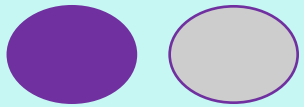

Let's Try!

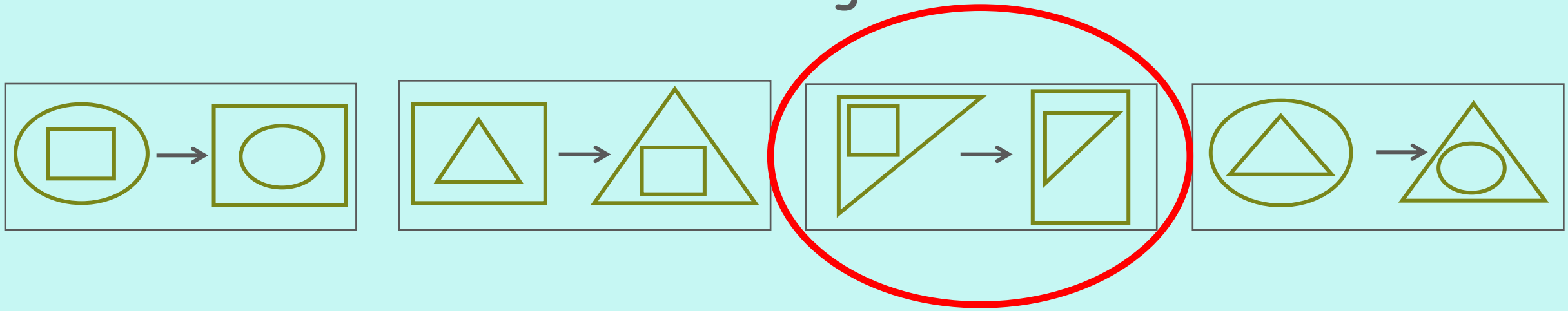

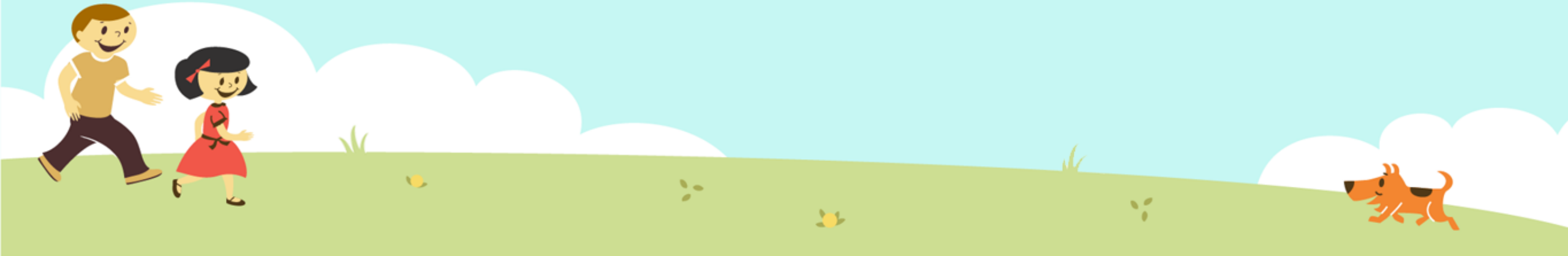

Study the pattern.
Circle the one that does not belong.

Look for Patterns + Make A List

How many ovals are in Figure 5?

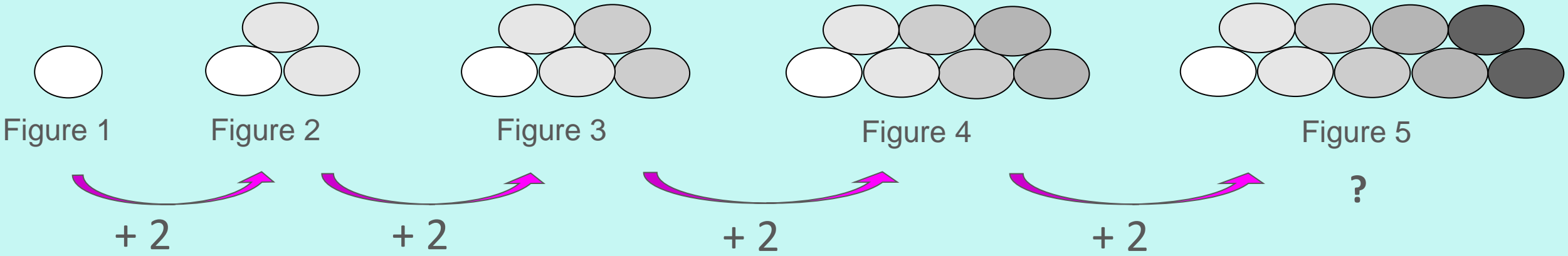

What is the rule of the pattern?

Figure 1	1
Figure 2	1 + 2 = 3
Figure 3	3 + 2 = 5
Figure 4	5 + 2 = 7
Figure 5	7 + 2 = 9

There are 9 ovals in Figure 5.

Let's Try!

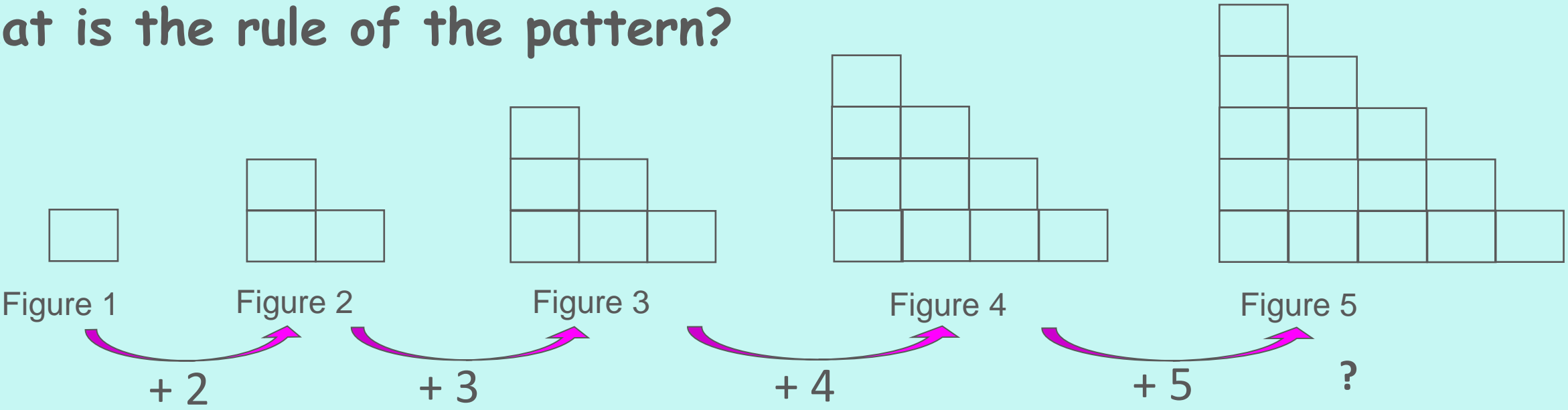

How many squares are there in Figure 5?
What is the rule of the pattern?

Figure 1	1
Figure 2	1 + 2 = 3
Figure 3	3 + 3 = 6
Figure 4	6 + 4 = 10
Figure 5	10 + 5 = 15

There are 15 squares in Figure 5.

Guess & Check

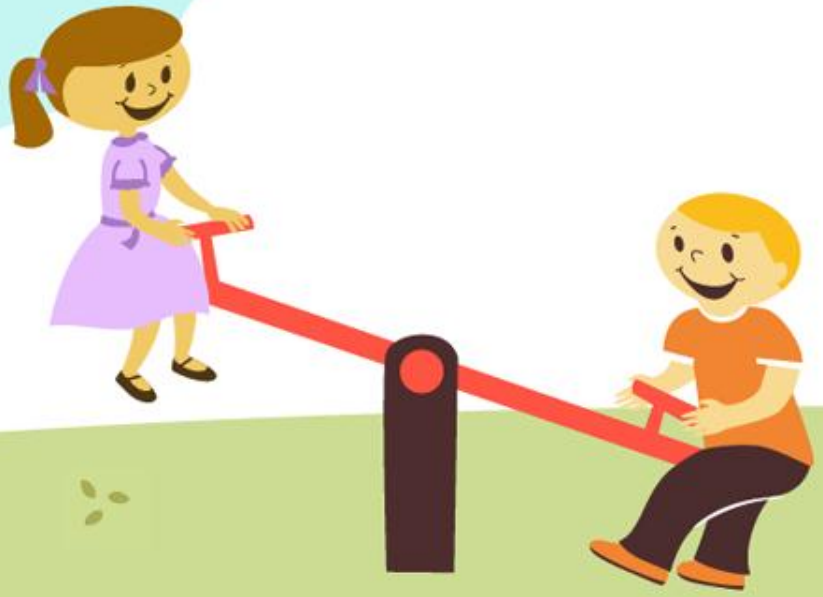

Guess and Check

- Involves making appropriate and intelligent guesses to derive the solution

- Can be shown through the drawing of diagrams or through the use of mathematical number sentences

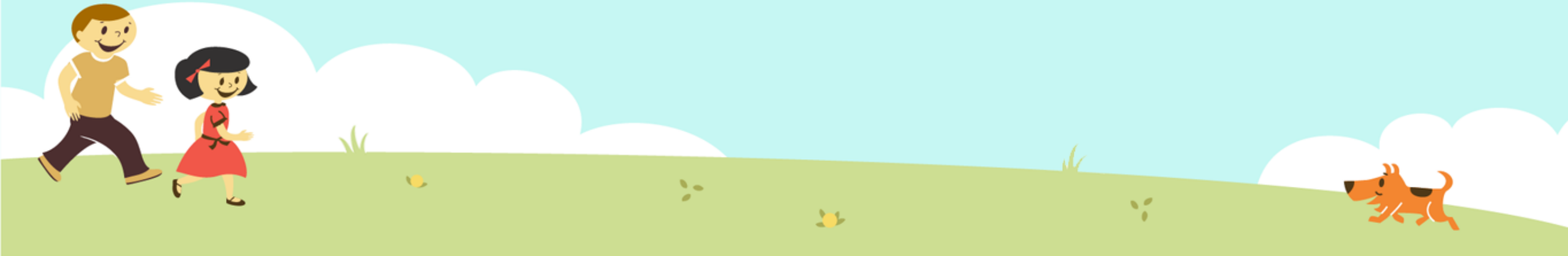

Mr Lee has 10 tricycles and bicycles in his shop. There are 24 wheels in all. How many tricycles and bicycles does Mr Lee have in his shop?

Number of tricycles	Number of wheels	Number of bicycles	Number of wheels	Total number of wheels	Check
5	5 x 3 = 15	5	5 x 2 = 10	15 + 10 = 25	✗
4	4 x 3 = 12	6	6 x 2 = 12	12 + 12 = 24	✓

Mr Lee has 4 tricycles and 6 bicycles in his shop.

Mr Lee has 10 tricycles and bicycles in his shop. There are 24 wheels in all. How many tricycles and bicycles does Mr Lee have in his shop?

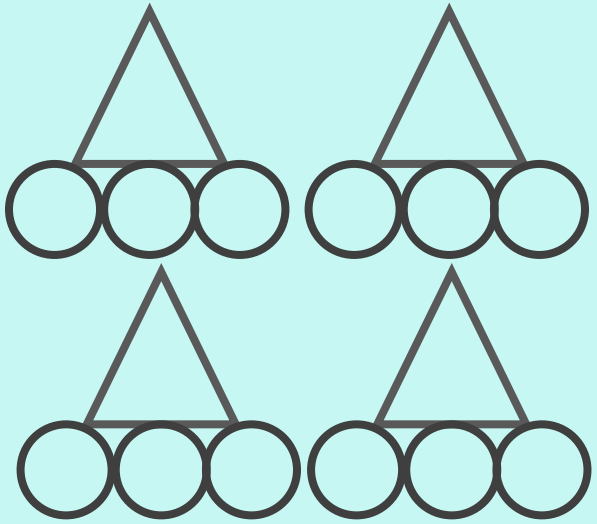

4 x 3 = 12 wheels

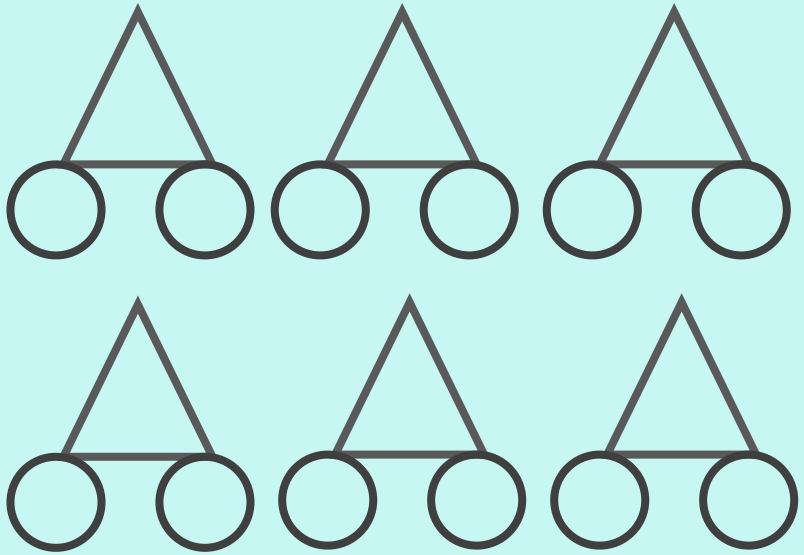

6 x 2 = 12 wheels

12 + 12 = 24 wheels

Mr Lee has _4_ tricycles and _6_ bicycles in his shop.

A shopkeeper has 41 apples and oranges. He packed the oranges into bags of 3 and the apples into bags of 4. He used 12 bags altogether. How many bags of oranges and apples did he have?

Number of bags	Number of oranges	Number of bags	Number of apples	Total number of fruits	Check
6	6 x 3 = 18	6	6 x 4 = 24	18 + 24 = 42	✗
7	7 x 3 = 21	5	5 x 4 = 20	21 + 20 = 41	✓

He had 7 bags of oranges and 5 bags of apples.

A shopkeeper has 41 apples and oranges. He packed the oranges into bags of 3 and the apples into bags of 4. He used 12 bags altogether. How many bags of oranges and apples did he have?

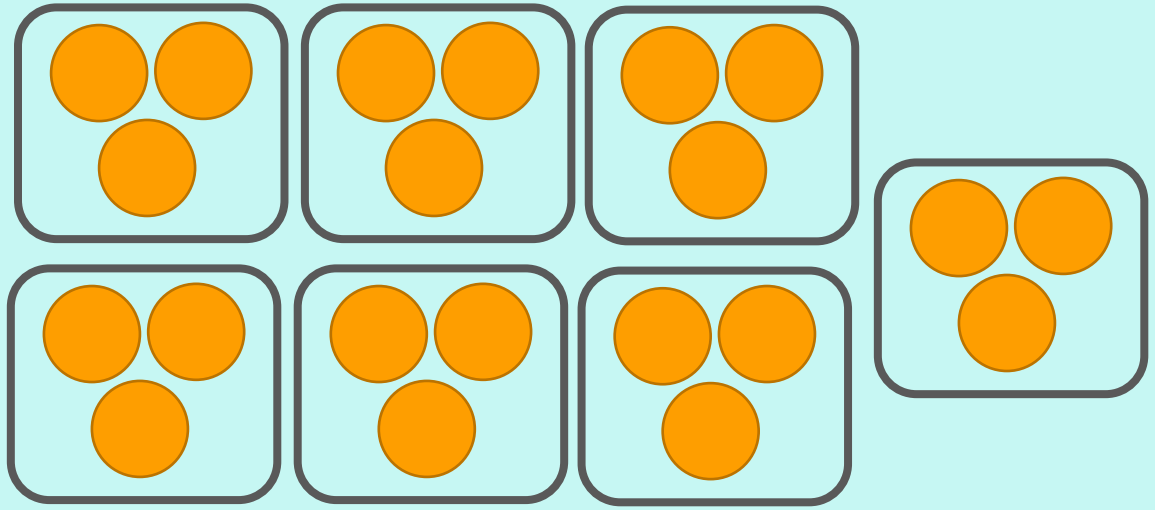

7 x 3 = 21 oranges

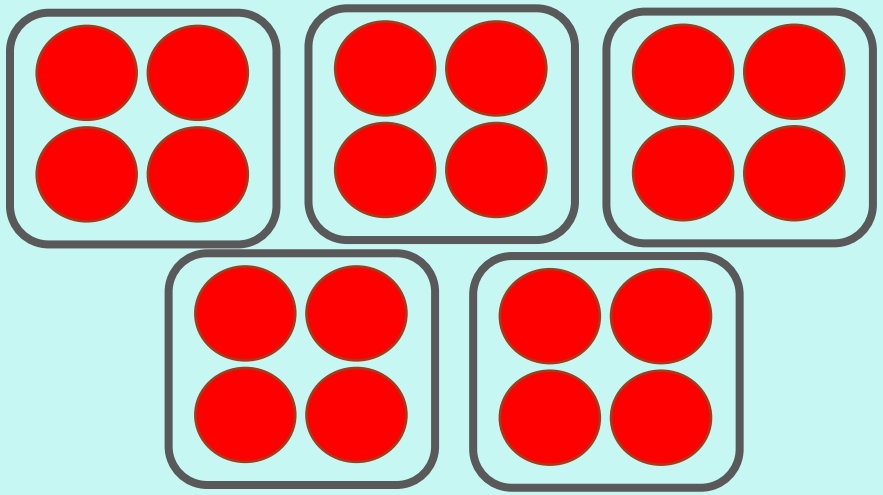

5 x 4 = 20 apples

21 + 20 = 41

He had 7 bags of oranges and 5 bags of apples.

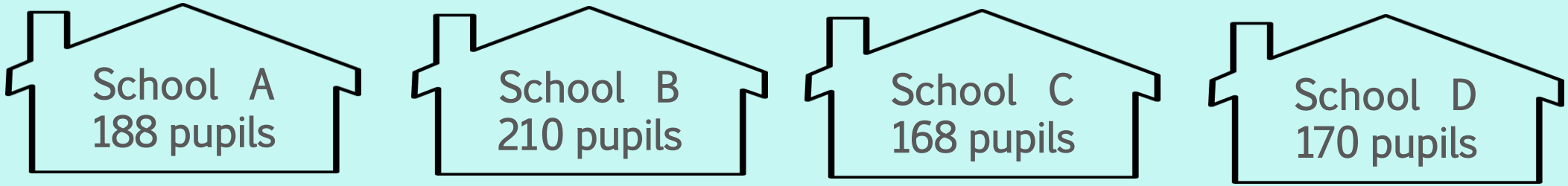

Three schools went to the zoo last Friday. There were 568 pupils at the zoo altogether. Which three schools went to the zoo last Friday?

Schools A, B, C → 188 + 210 + 168 = 566 pupils ✗

Schools A, B, D → 188 + 210 + 170 = 568 pupils ✓

The three schools are School A, School B and School D.

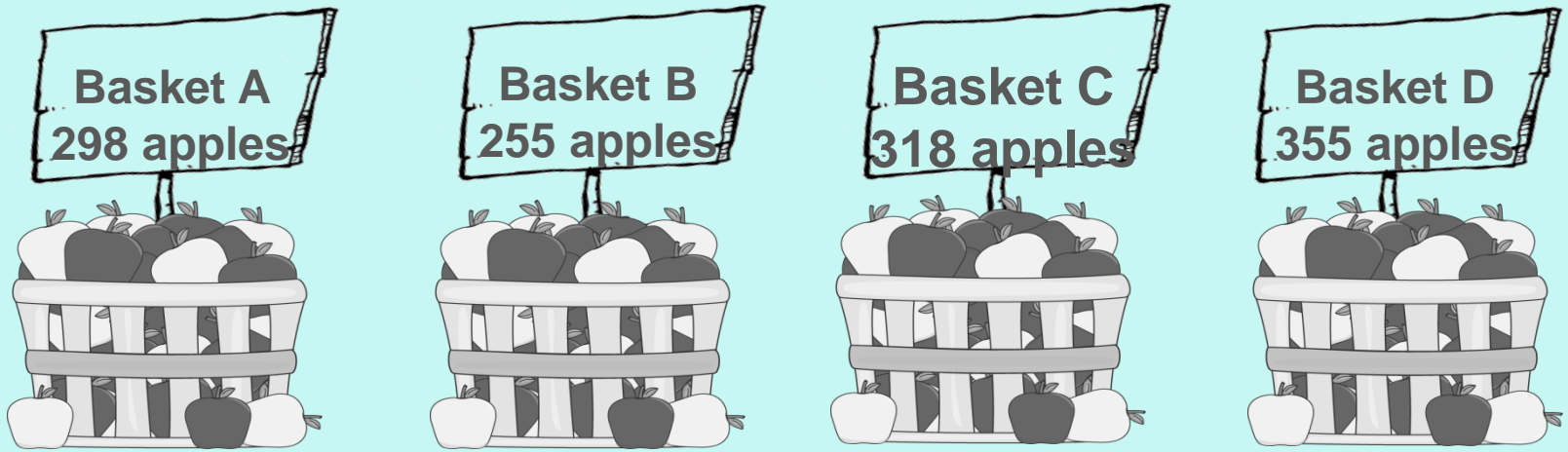

Farmer John bought 3 baskets of apples at the market. He bought 971 apples altogether. Which 3 baskets of apples did he buy from the market?

Baskets A, B, C → 298 + 255 + 318 = 871 apples ✗

Baskets A, B, D → 298 + 255 + 355 = 908 apples ✗

Baskets A, C, D → 298 + 318 + 355 = 971 apples ✓

Farmer John bought Baskets A, C and D.